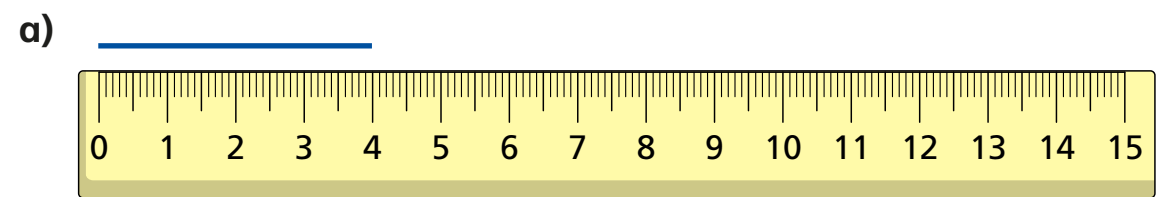
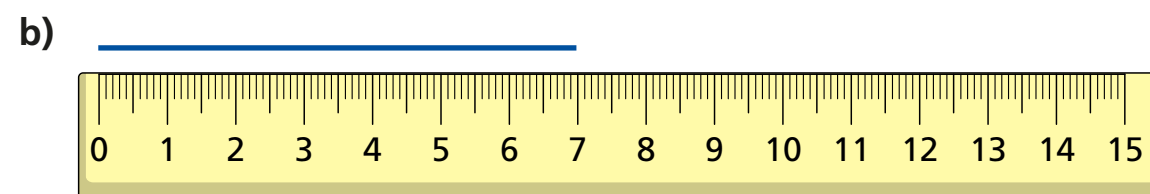


Measure length

1 What is the length of each line?



cm

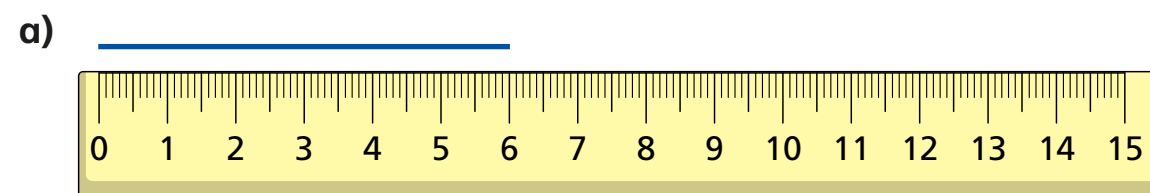


cm

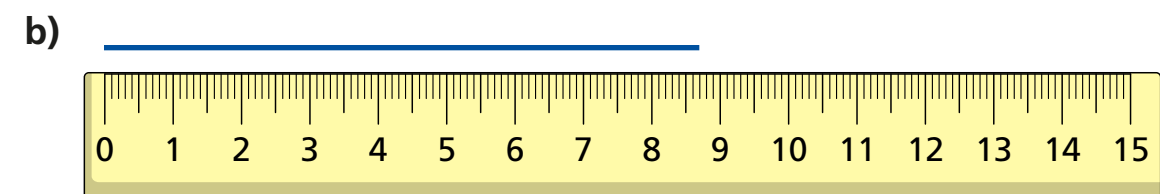


cm


2 Write the length of each line to the nearest millimetre.



mm



mm



mm

3 Use a ruler to draw lines of these lengths.


a) 5 cm



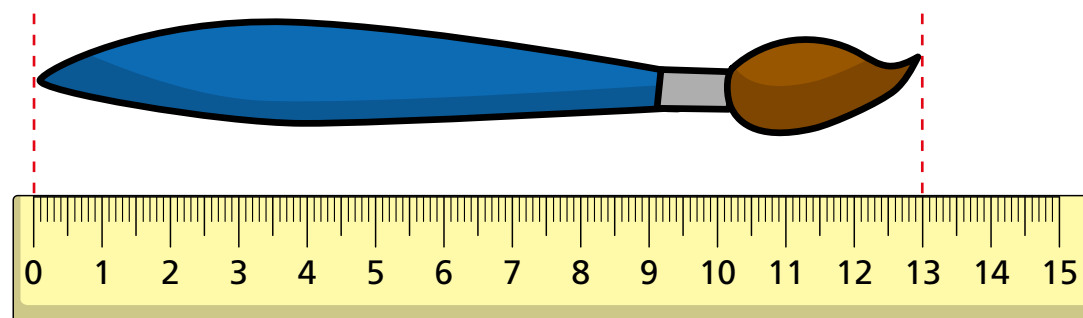
b) 75 mm



c) 42 mm

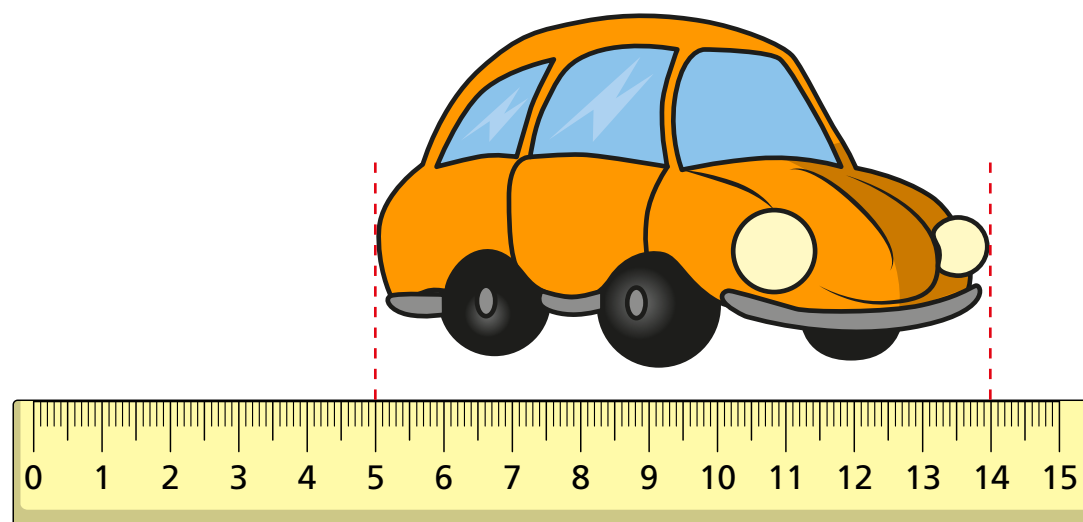


4 How long is the paintbrush?




The paintbrush is cm long.

5 How long is the toy car?



The toy car is cm long.

6 How tall is the baby giraffe?



The baby giraffe is m and cm tall.

7 Tick the most sensible estimate for the height of a classroom door.

20 cm

☐

2 m

☐

20 m

☐

8 Find items in the classroom that are the following lengths. Write your answers in the table.

Less than 10 cm long	Between 10 cm and 1 m long	More than 1 m tall
<input type="text"/>	<input type="text"/>	<input type="text"/>

Compare with a partner.

