Find and Make Number Bonds

7. Complete and match the related number bonds to find the odd one out.

A.

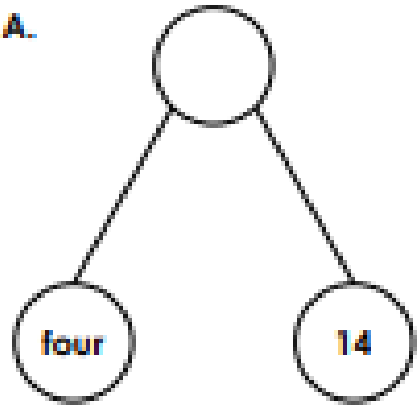

B.

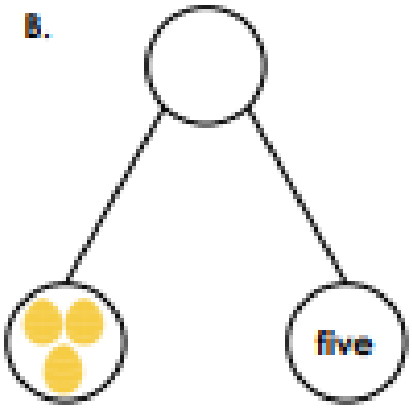

C.

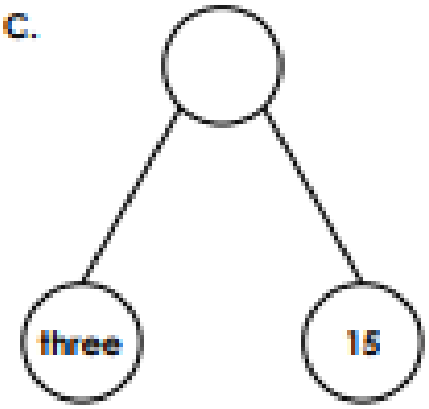

8. Complete the representations and then match them to a related number bond.

A.

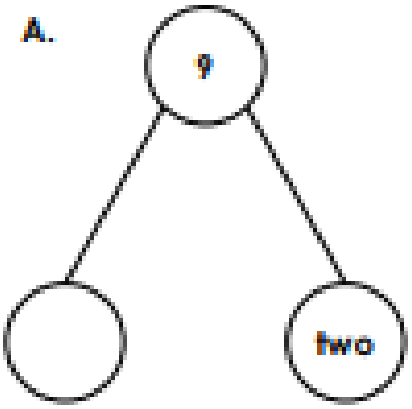

B.

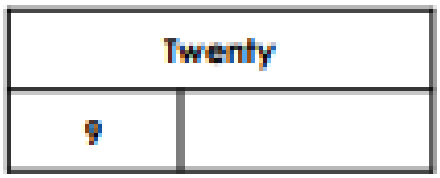

C.

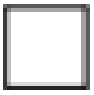

+ thirteen = 19

17 + 2 | nine + 1 | 3 + six | ten + 10

9. Olivia says,

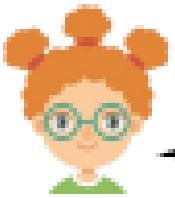

I know six + thirteen = nineteen. I think there are only six more ways of representing 19.

Is she correct? Prove it.